22405

11920

4 Hours / 70 Marks Seat No. | | | | | | | | |

Instructions :

(1) All Questions are *compulsory.*

(2) Illustrate your answers with neat sketches wherever necessary.

(3) Figures to the right indicate full marks.

(4) Assume suitable data, if necessary.

(5) Use of Non-programmable Electronic Pocket Calculator is permissible.

(6) Mobile Phone, Pager and any other Electronic Communication devices are not permissible in Examination Hall.

Marks

1. Attempt any THREE of the following : 3 × 4 = 12

(a) Draw graphical symbols as per IS 962 – 1989.

(i) Brickwork

(ii) Partition Block

(iii) Wood

(iv) Single shutter door

(b) (i) Suggest suitable scale for following :

(1) Location plan

(2) Poor details

(ii) Define prospect and ventilation in principles of planning.

(c) State the purpose of writing the construction notes in the working drawing.

(d) Define the terms :

(i) Centre of vision

(ii) Picture plane

(e) State the purpose of preparing data drawing and measures drawing. (At least two purposes each)

2. Draw to a suitable scale the line plan of a post office for a taluka place with different units. Also, show position of doors, windows and dimensions of each room. **10**

3.

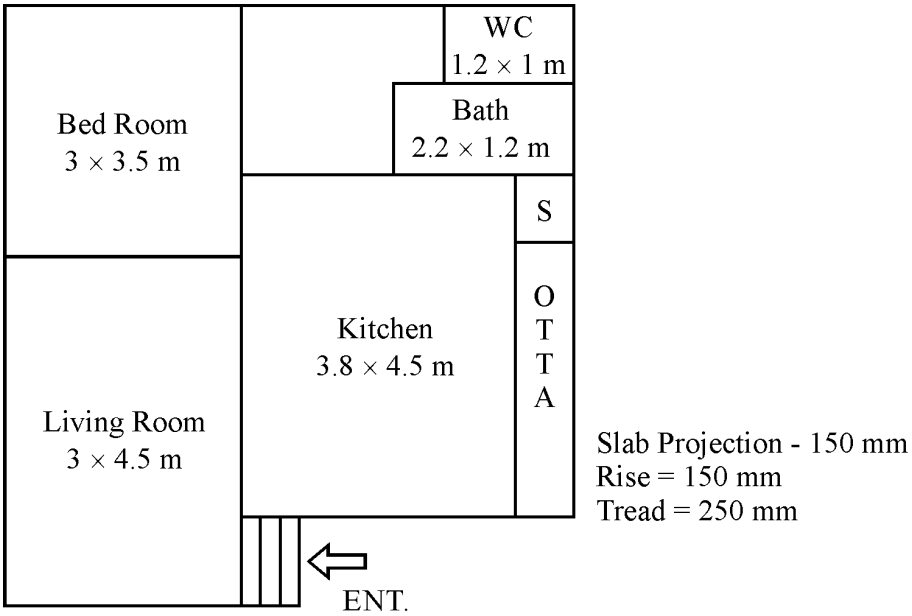

Fig. 1

4. Attempt any TWO of the following : 2 × 6 = 12

Attempt the following : **12**

Fig. No. 1 shows a line plane of residential building. Draw developed plan with suitable scale. Show all dimensions and label the parts.

Given data :

(1) Super structure consists of B.B. Masonry with walls 230 mm thick and internal walls for bath and W.C. 110 mm thick.

(2) Assume Chajja projection 450 mm.

(3) Plinth height 600 mm.

(4) Width of main door 1.2 m, internal door 0.9 m and window 1.2 m, ventilator/louvres – 0.8 m.

Assume suitable data if necessary.

(a) State the importance of submission drawing and working drawing in civil engineering works.

(b)

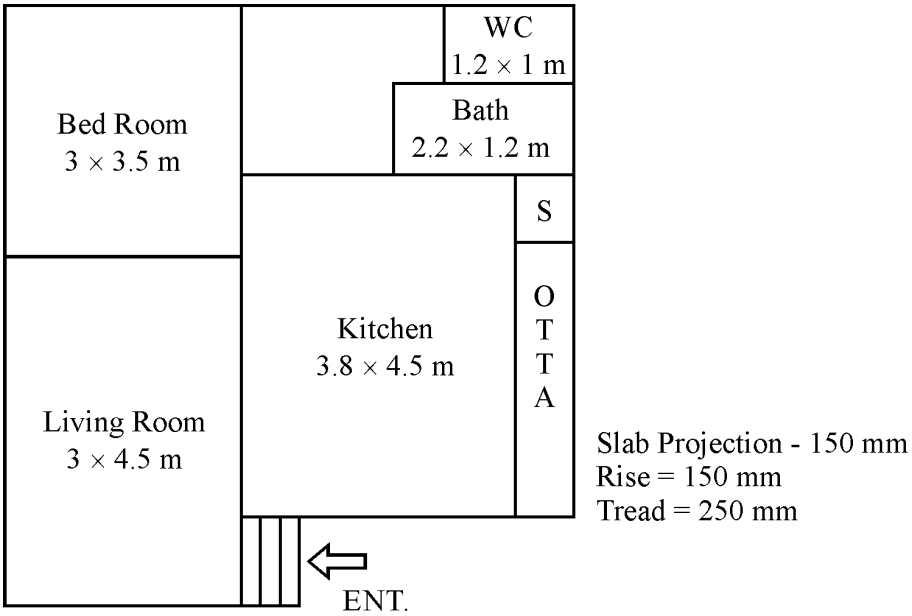

Fig. 1

Prepare schedule of openings and area statement table for fig. No. 1.

(c) Differentiate between load bearing and framed structure.

5. Attempt any TWO of the following : 2 × 6 = 12

(a) Enlist the various documents and drawings required for municipal sanction.

(b) Define following :

(i) Floor Area

(ii) Super built up Area

(iii) Carpet Area

(c) Suggest various units and their sizes for primary health centre for the structure constructed in a village.

6. Attempt any ONE of the following : 1 × 12 = 12

(a)

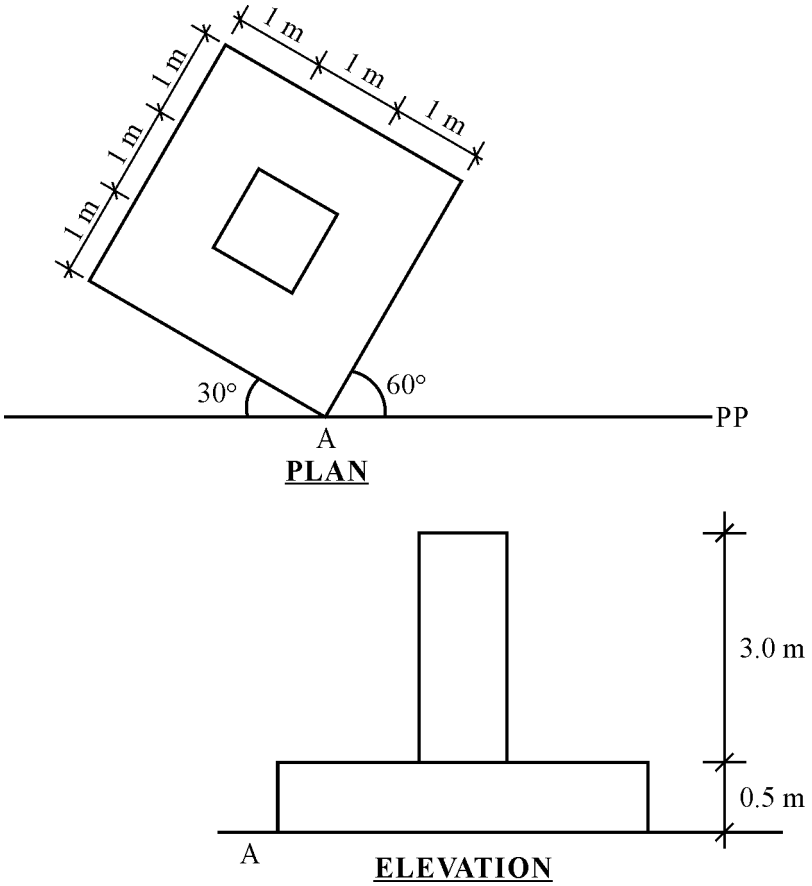

Fig. 2

A plan and elevation of pedestal is shown in fig. No. 2. Corner 'A' touches the picture plane and observer is exactly opposite the corner at 5 m distance. Eye level is 1.5 m. Draw two point perspective with 30-60 angles.

(b) Draw a plan and section of single flight of an RCC stair case from following data :

(i) Number of Risers – 10 Nos. of 160 mm height.

(ii) Number of treads – 9 Nos. of 250 mm width

(iii) Width of stair case – 1000 mm

(iv) Landing at top is – 1000 × 1000 mm